NET EXPLANATIONS

ONLINE EXAM STUDY MATERIAL

Worksheet 2

Name_____

Std._____ , Sec. _____

Roll No. _____

2) Fill in the missing numbers.

a)

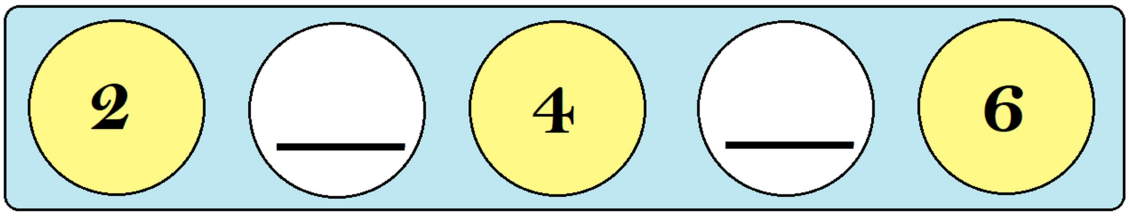

b)

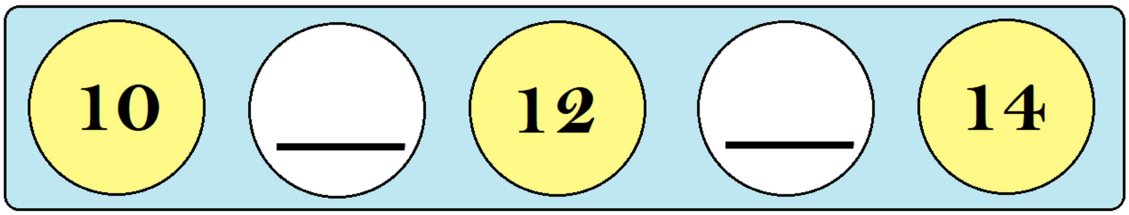

C)

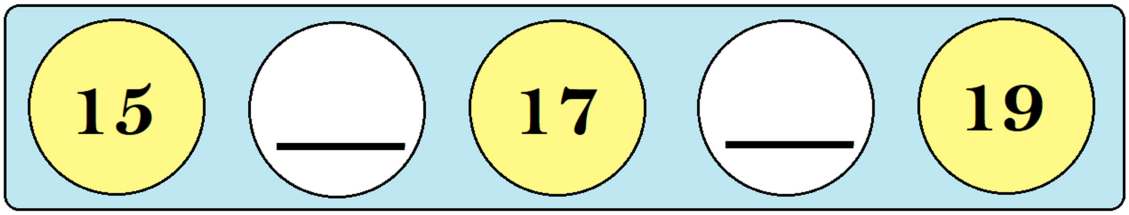

d)

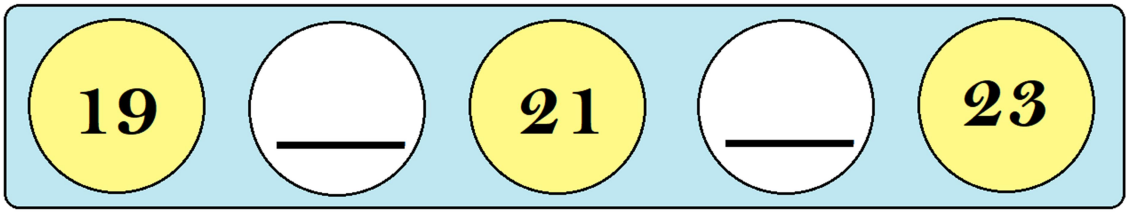

e)

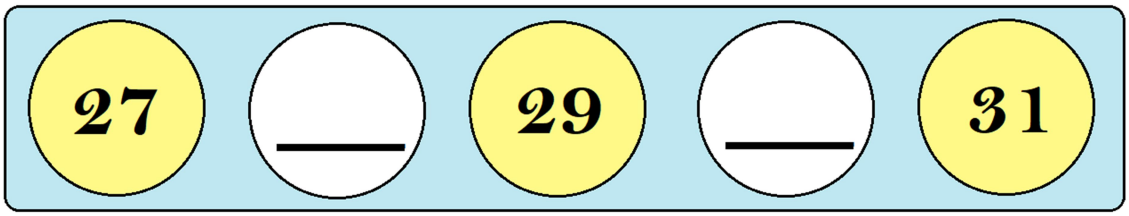

f)

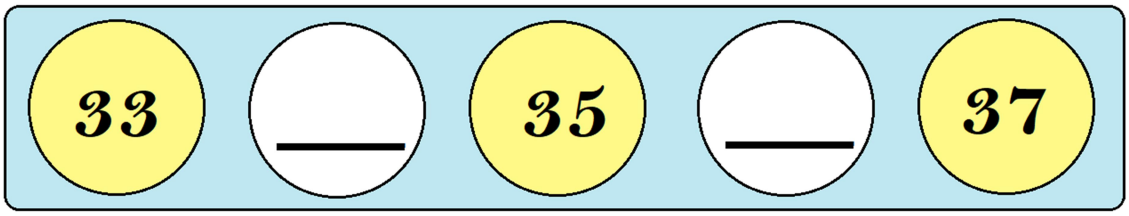

g)

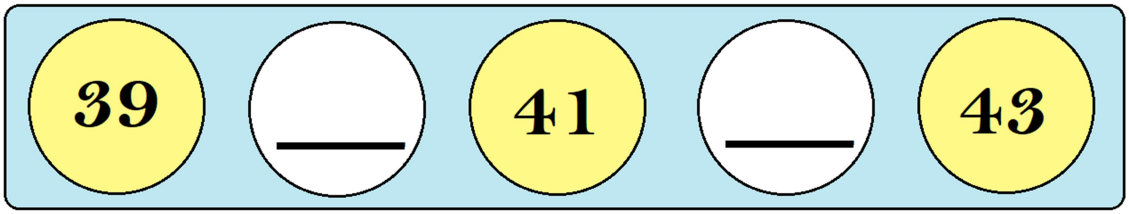

h)

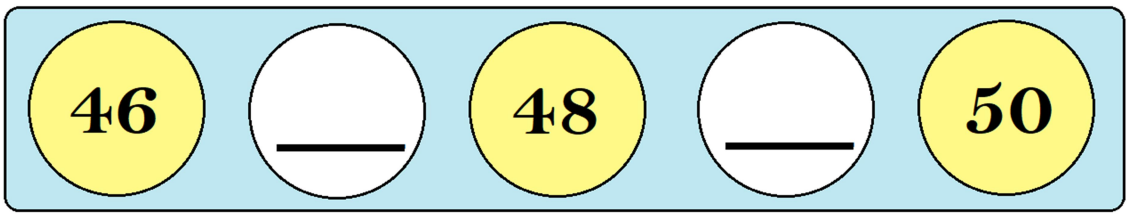