NET EXPLANATIONS

ONLINE EXAM STUDY MATERIAL

Worksheet 1

Name_____

Std._____ , Sec. _____

Roll No. _____

1) Count the number of the shapes and write the number in given space.

a)

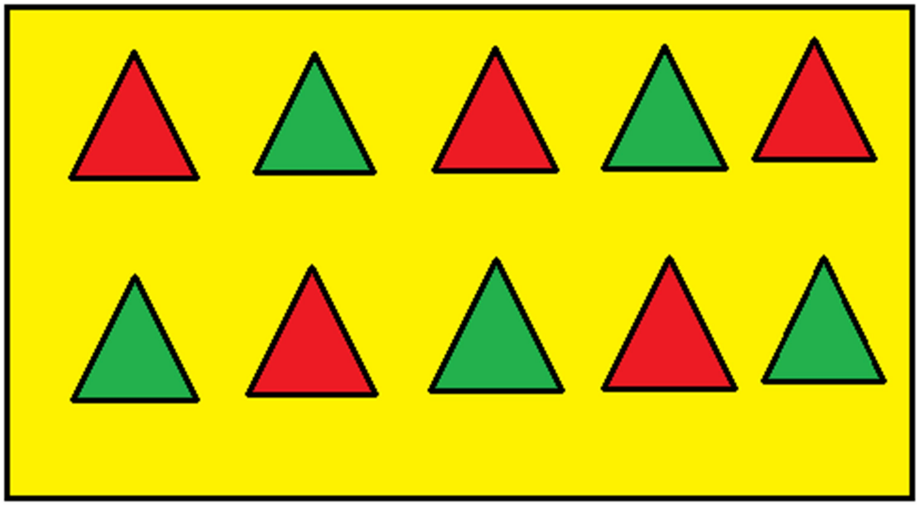

Number of Red triangles_____

Number of Green Triangles_____

Total number of Triangles_____

b)

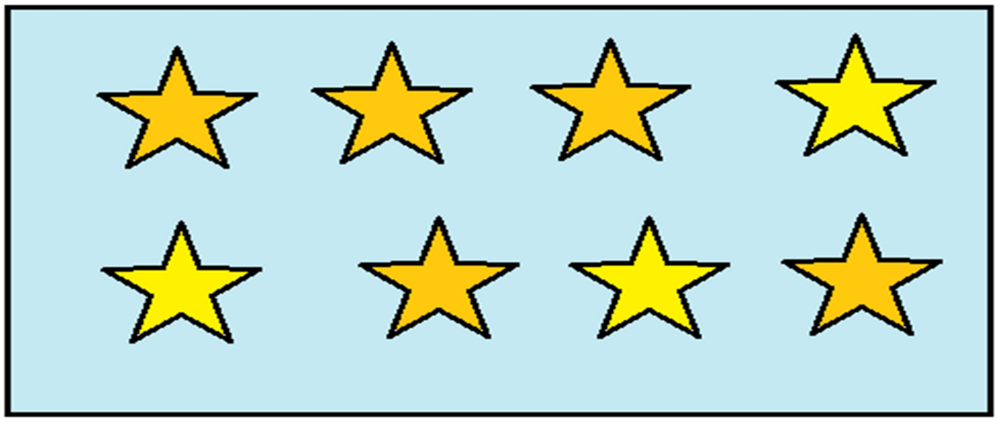

Number of Golden Stars _____

Number of Yellow Stars _____

Total number of Stars _____

c)

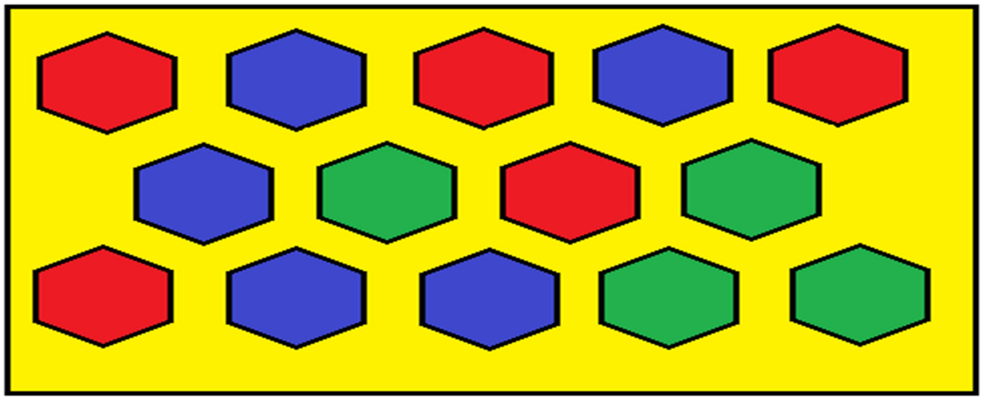

Number of Red Hexagons _____

Number of Green Hexagons _____

Number of Indigo Hexagons _____

Total number of Triangles_____

d)

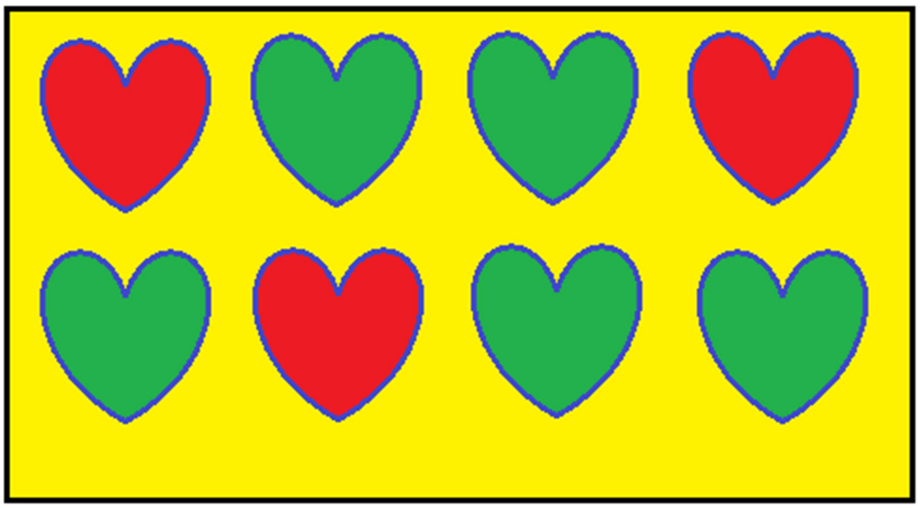

Number of Red Hearts _____

Number of Green Hearts _____

Total number of Hearts _____

e)

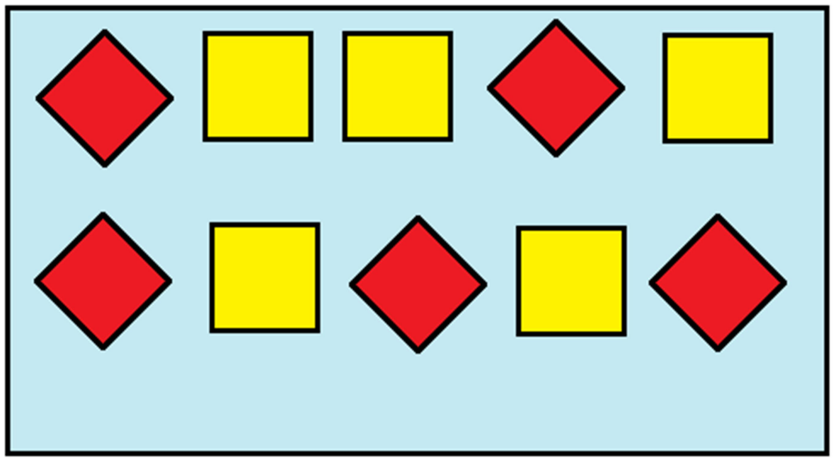

Number of Red Squares _____

Number of Yellow Squares _____

Total number of Squares _____