NET EXPLANATIONS

ONLINE EXAM STUDY MATERIAL

Worksheet 2

Name_____

Std._____, Sec. _____

Roll No. _____

2) Identify the shapes and count their numbers. Write down the numbers in the given blanks.

a)

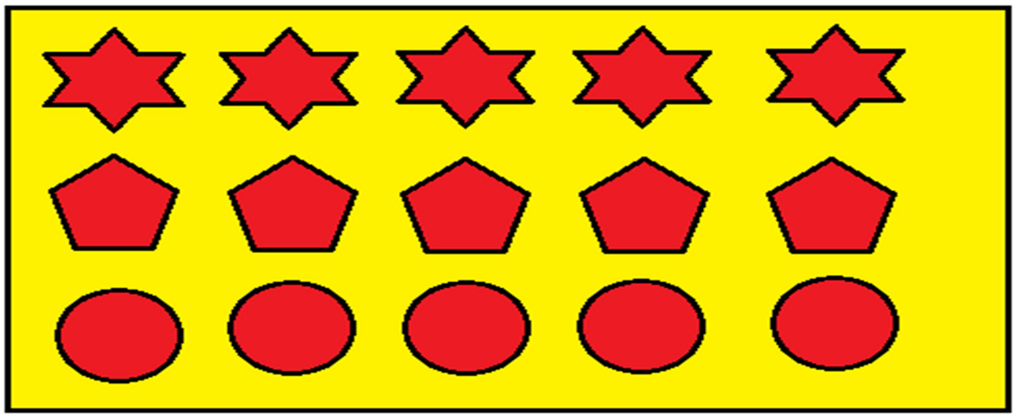

Number of Stars _____

Number of Pentagons _____

Number of Circles _____

Total number of Shapes _____

b)

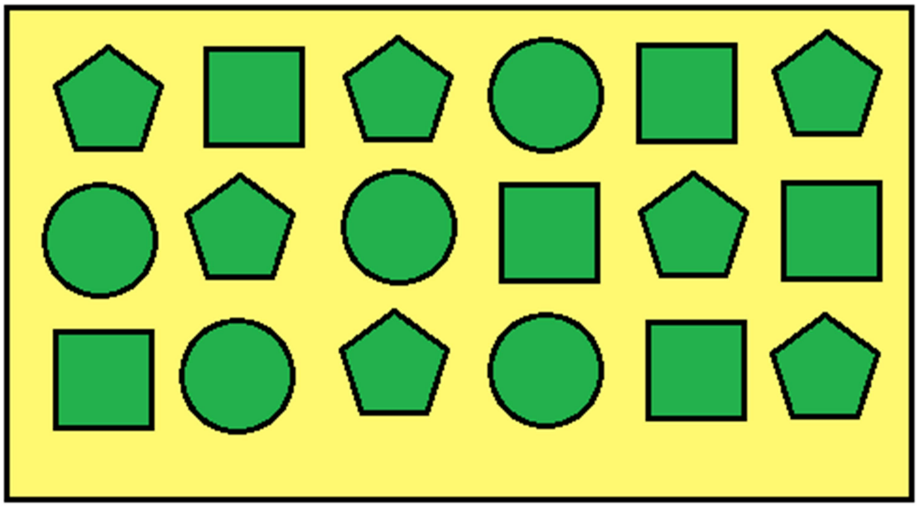

Number of Pentagons _____

Number of Circles _____

Number of Squares _____

Total number of shapes _____

c)

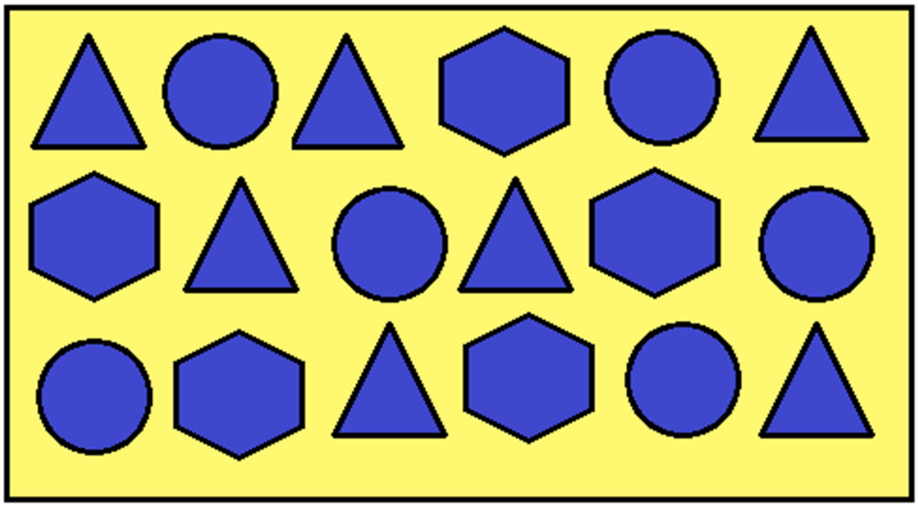

Number of Triangles _____

Number of Circles _____

Number of Hexagons _____

Total number of Triangles_____

d)

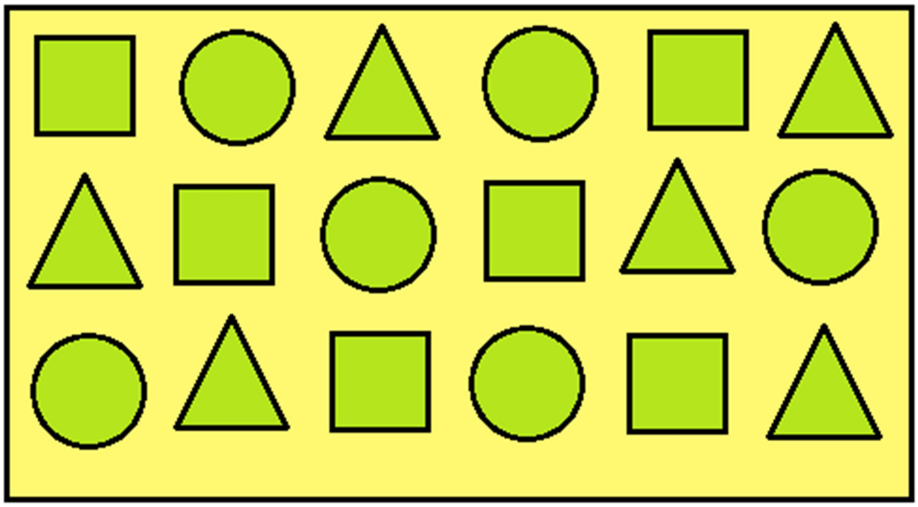

Number of Squares _____

Number of Circles _____

Number of Triangles _____

Total number of Shapes _____

e)

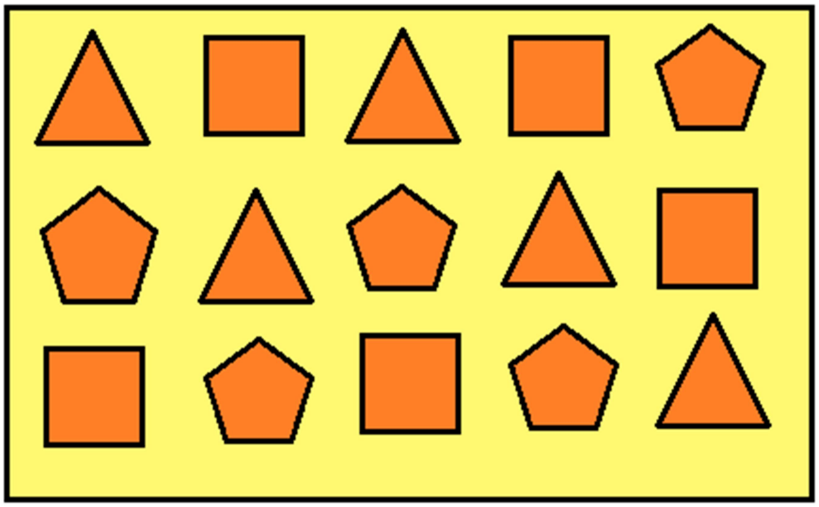

Number of Triangles _____

Number of Squares _____

Number of Pentagons _____

Total Number of Shapes _____