NET EXPLANATIONS

ONLINE EXAM STUDY MATERIAL

Worksheet 3

Name_____

Std._____ , Sec. _____

Roll No. _____

3) Write the time showing in the given clock faces and tell the difference between them.

A)

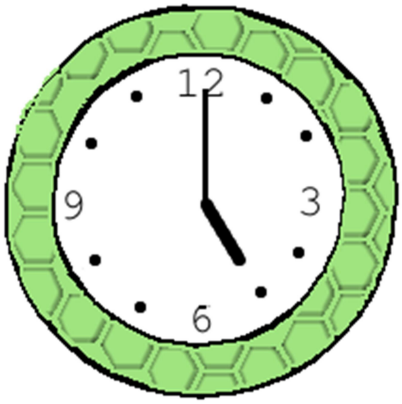

i)

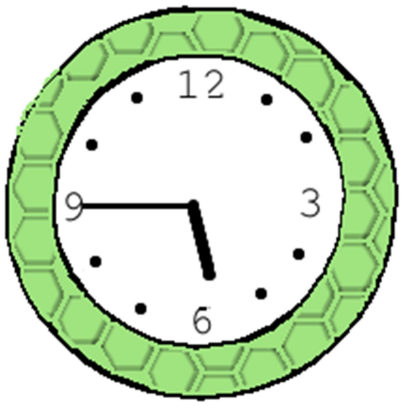

ii)

Time in clock i _____

Time in clock ii_____

Difference between them_____

B)

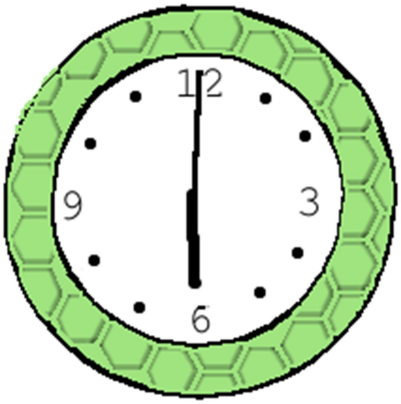

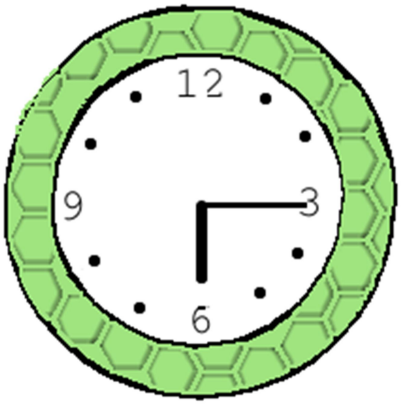

i) **ii)**

Time in clock i _____

Time in clock ii_____

Difference between them_____

C)

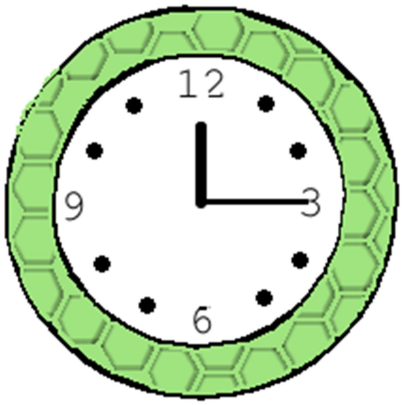

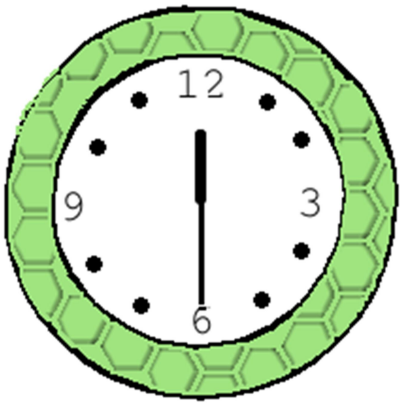

i) **ii)**

Time in clock i _____

Time in clock ii_____

Difference between them_____

NETEXPLANATIONS.COM

D)

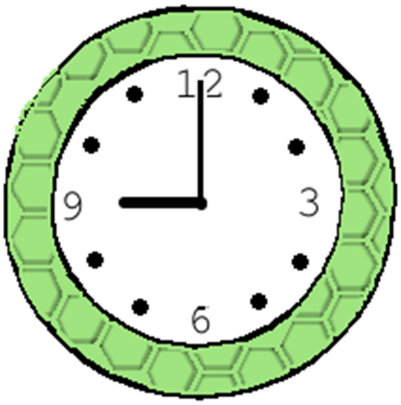

i)

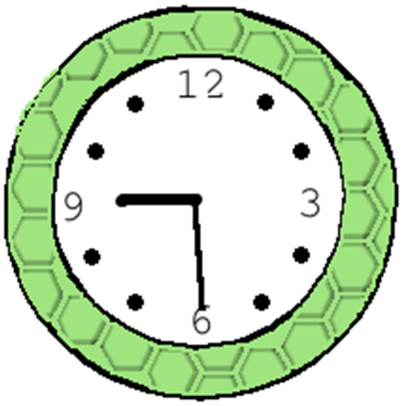

ii)

Time in clock i _____

Time in clock ii_____

Difference between them_____

E)

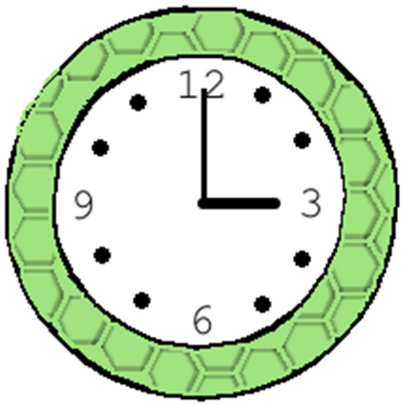

i)

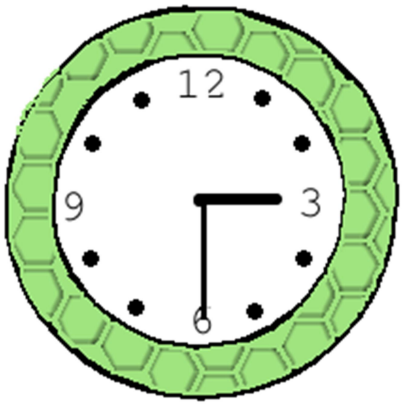

ii)

Time in clock i _____

Time in clock ii_____

Difference between them_____

F)

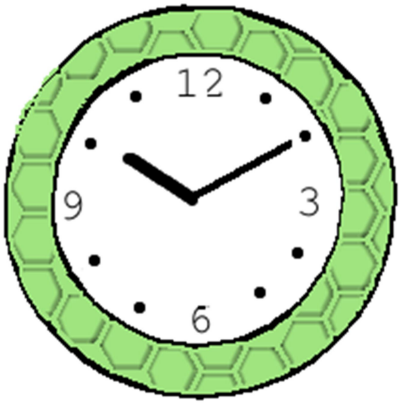

i)

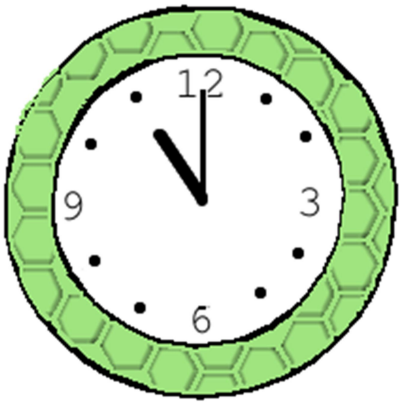

ii)

Time in clock i _____

Time in clock ii_____

Difference between them_____