Exercise 3 **MARK 20 (6+7+7)**

Level Hard

Question Fill the missing number given below with the help of images.

Images	**Answer**
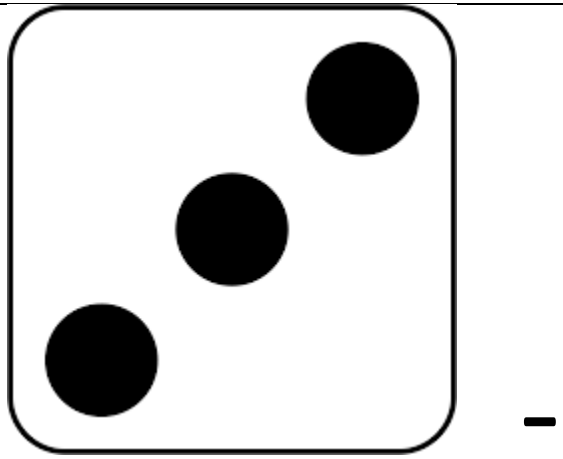 -	1
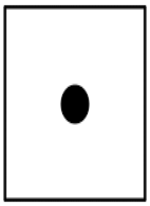 + + 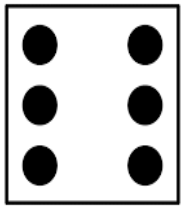	9
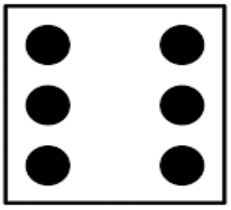 -	5