Exercise 1 **MARK 20 (6+7+7)**

Level Easy

Question Add the digits given below and write down the answer in respective column. Also name the shape that helped you counting in same column.

Image and digit	**Answer of count and name of shape**
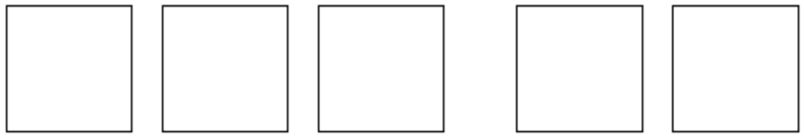	
3+2	
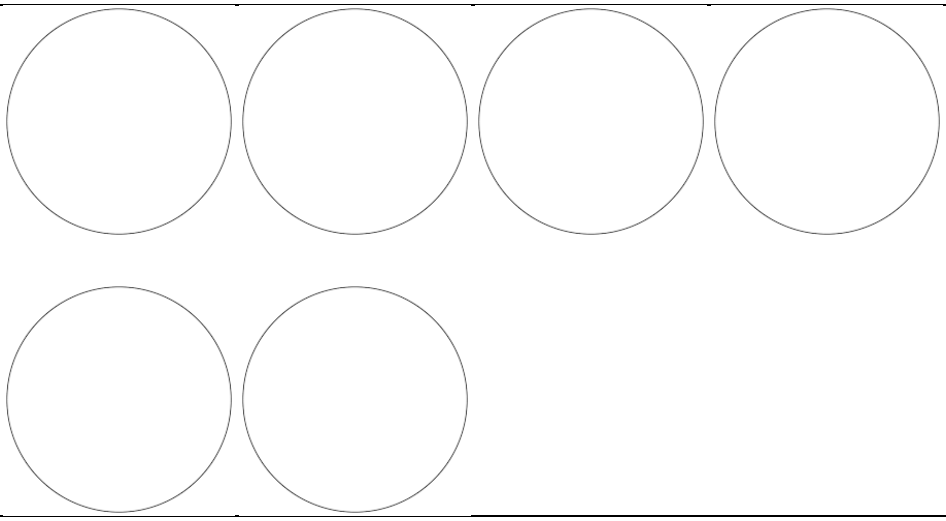	
4+2	
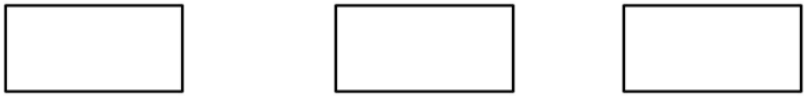	
1+1+2	