Exercise 3 **Mark 10 (2+2+3+3)**

Identify the larger number	**Answer**
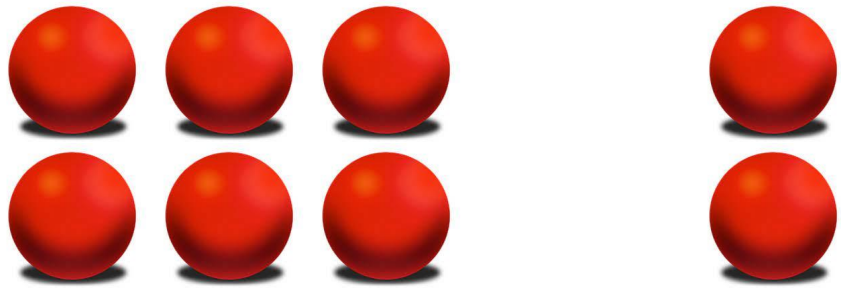	
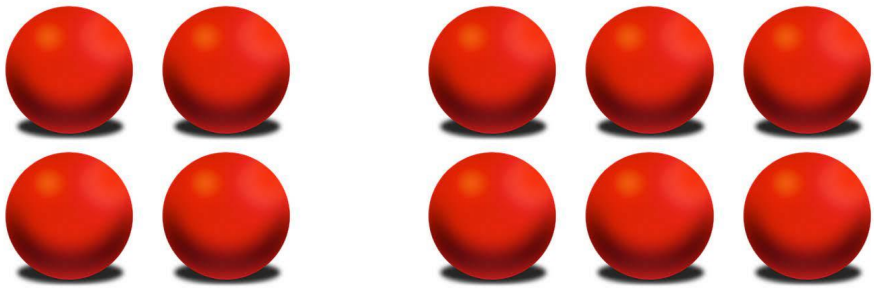	
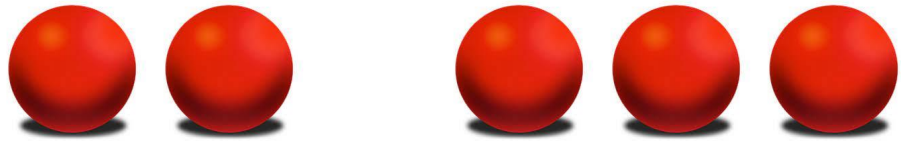	
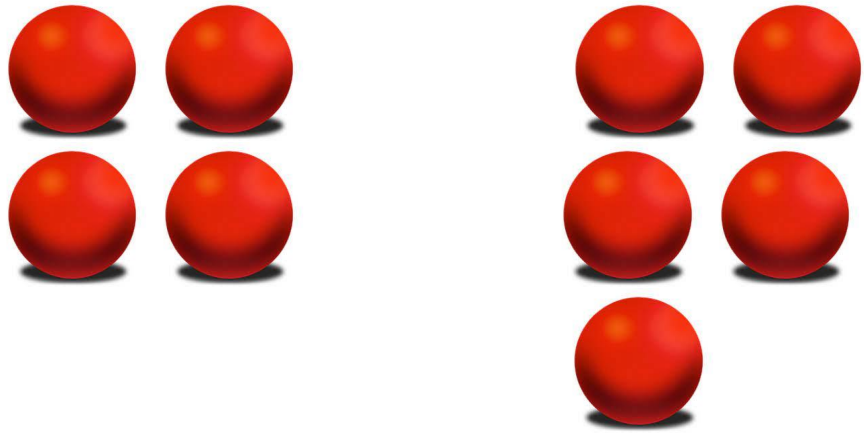	