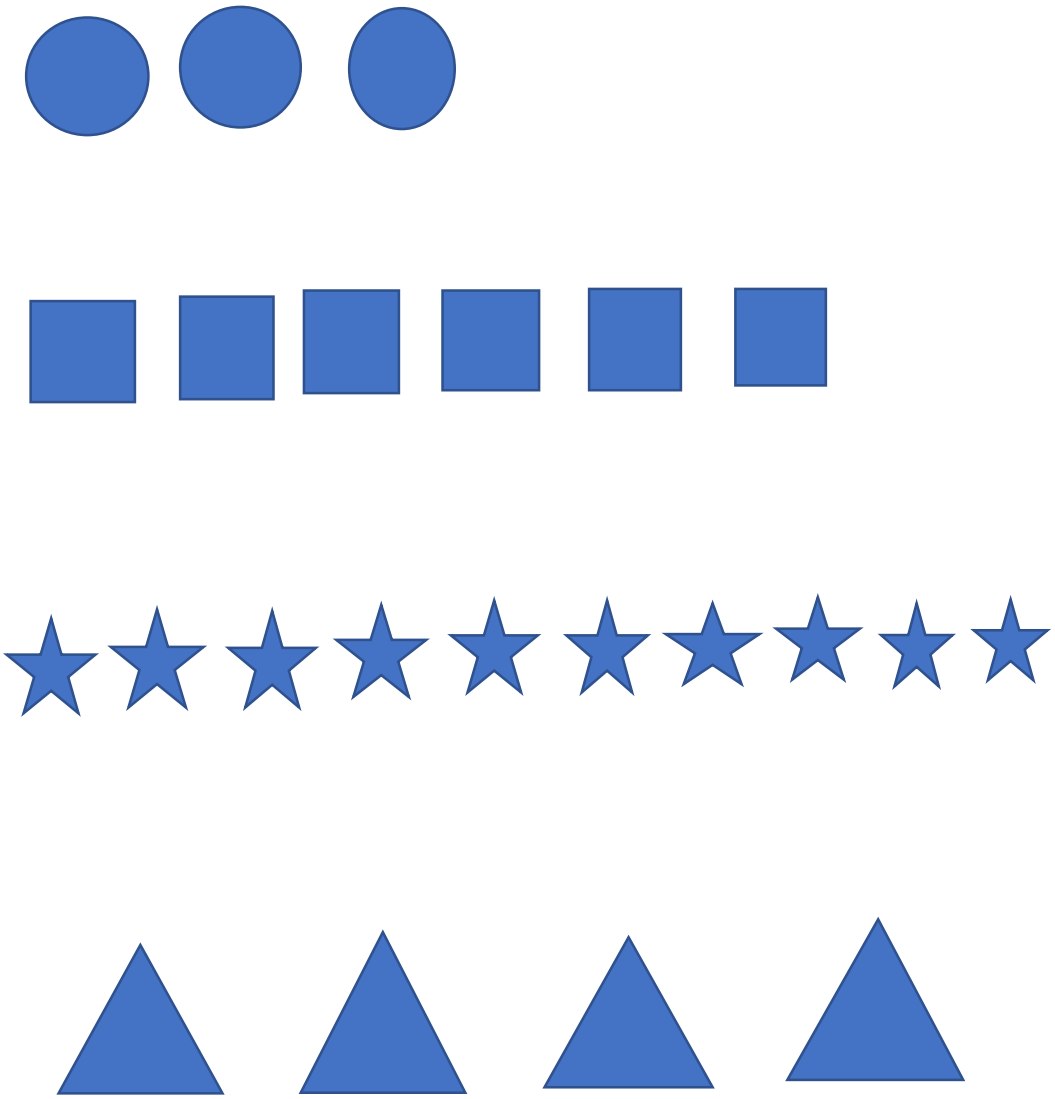

Count the shapes

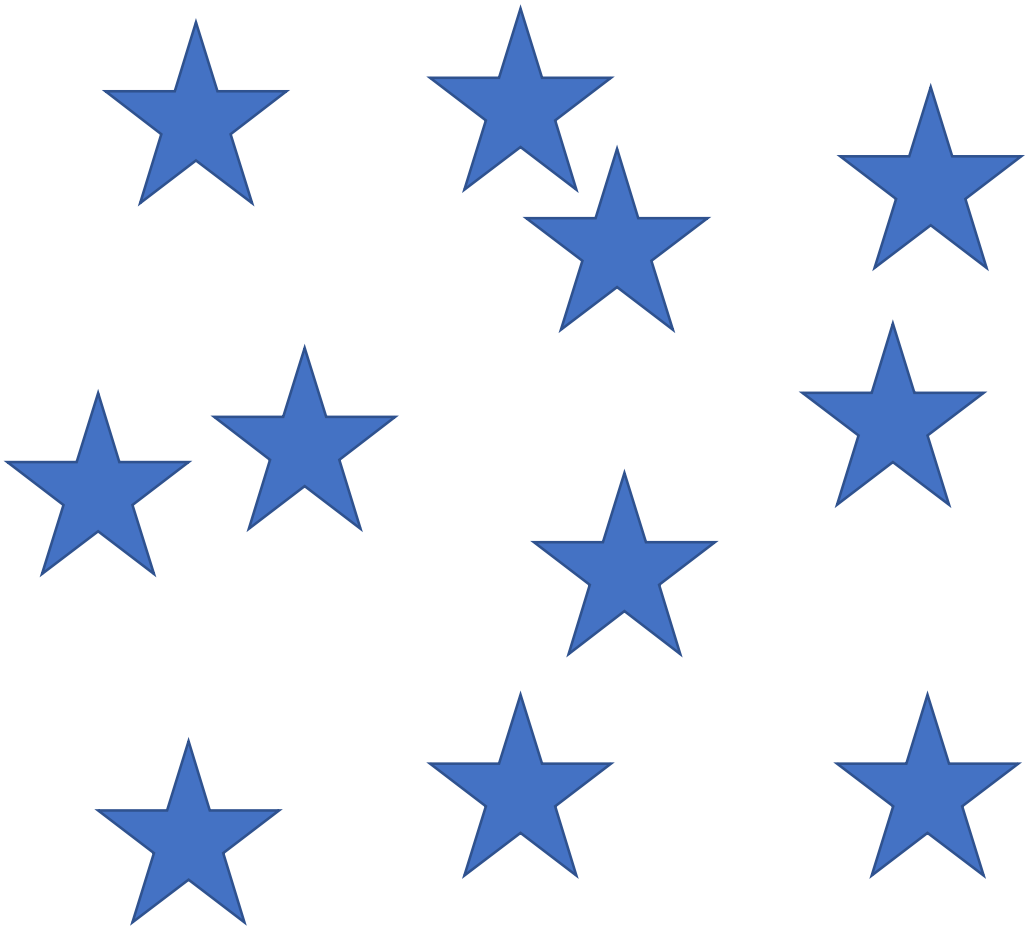

How many stars are there?

1	2	3	4	5
6	7	8	9	10

1)How many Circles are there?

2)

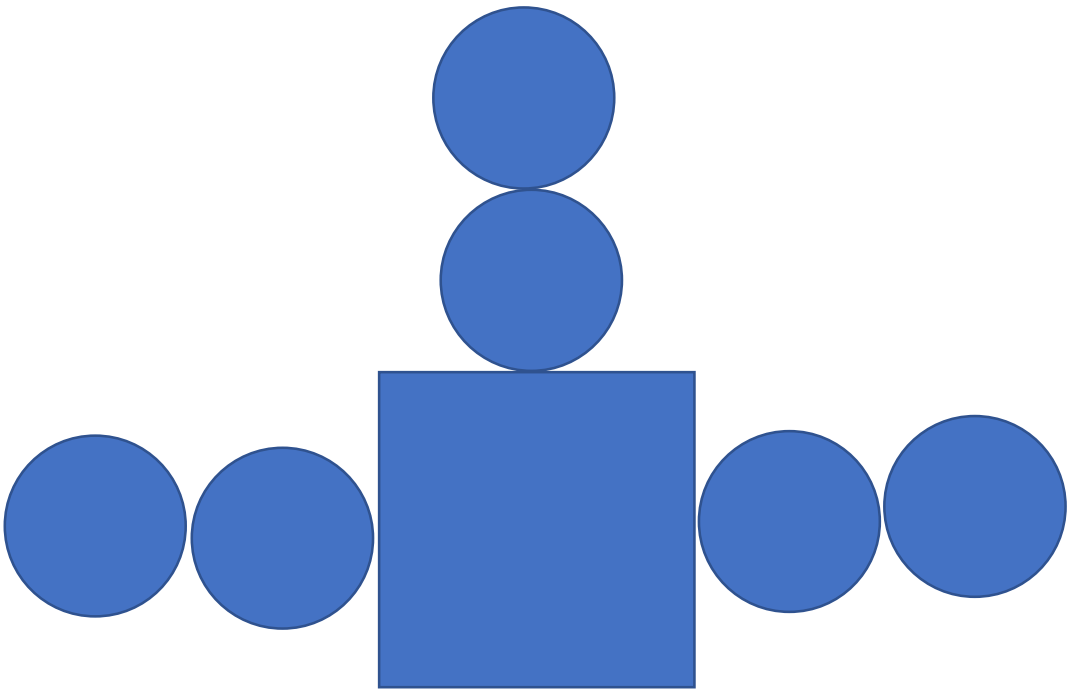

How many squares are there?

Tick the row that shows 3 objects 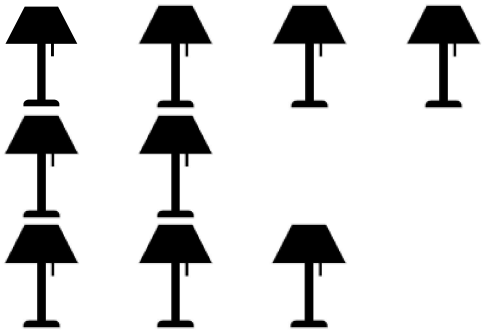	**Tick the row that shows 2 objects** 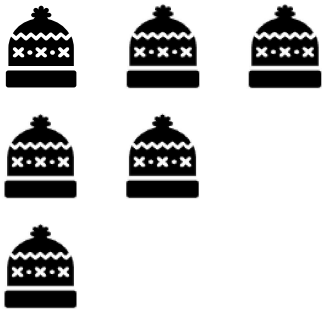
Tick the row that shows 5 objects 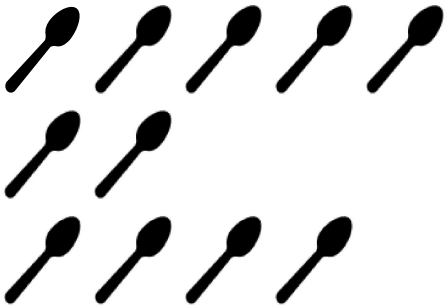	**Tick the row that shows 4 objects** 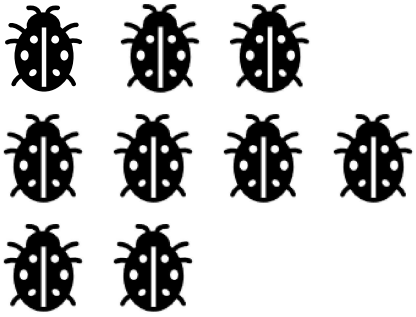
Tick the row that shows 1 objects 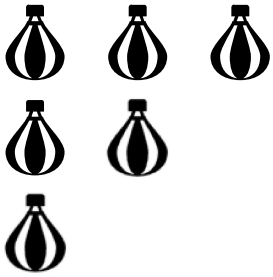	**Tick the row that shows 3 objects** 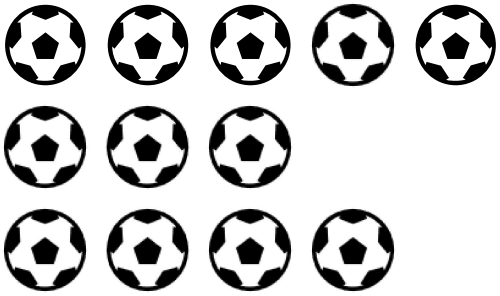